Bury the flags

How to play

Mini draws a line on the blackboard.

She writes numbers upto twenty.

She thinks of a number betweeen 1 and 20.

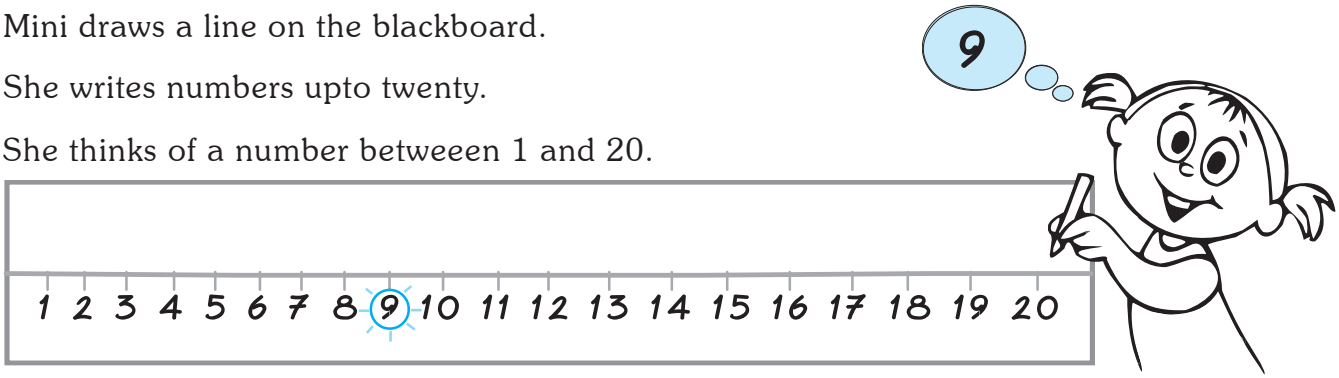

Tuttu tries to guess Mini's number.

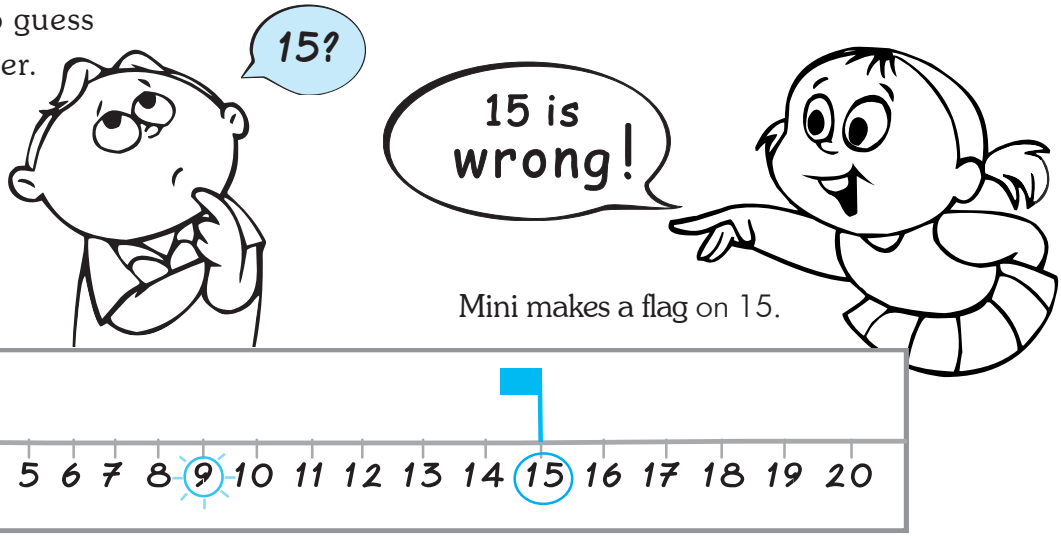

Mini makes a flag on 15.

Why does the flag point to the left ?

Because Mini's number is smaller than 15.

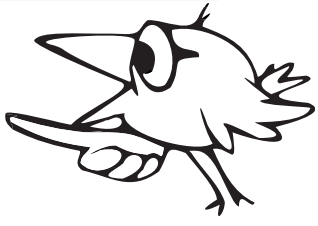

Now Smita tries to guess Mini's number.

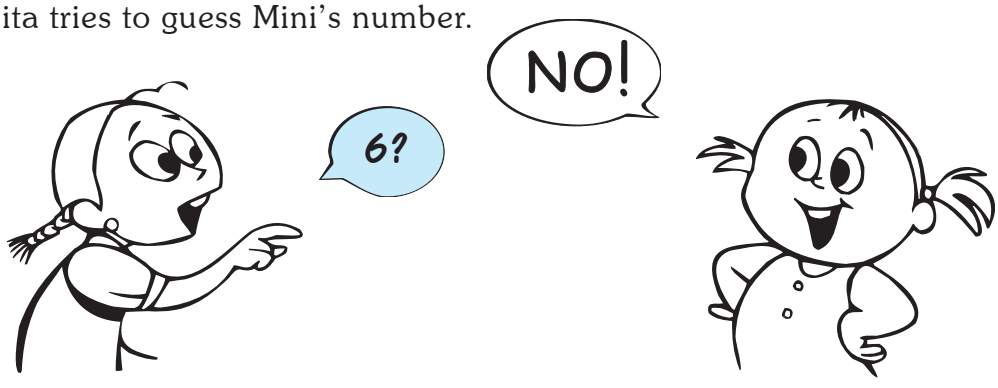

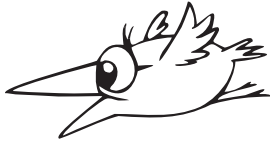

Mini makes a flag on 6.

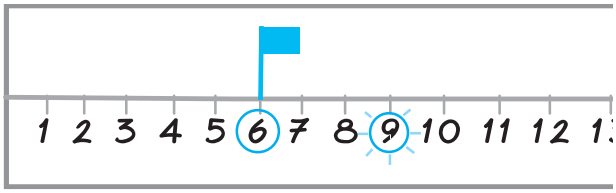

Why does the flag point to the right?

_____

_____

_____

Chunindar tries to guess too. . .

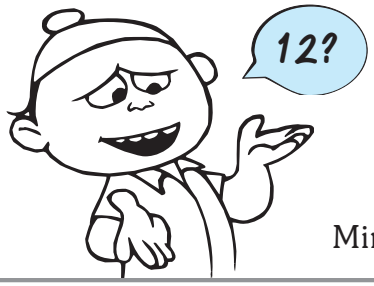

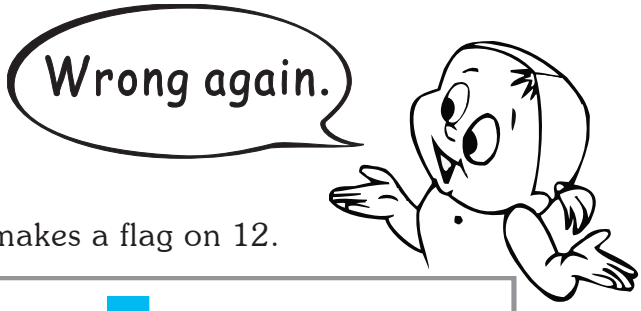

Mini makes a flag on 12.

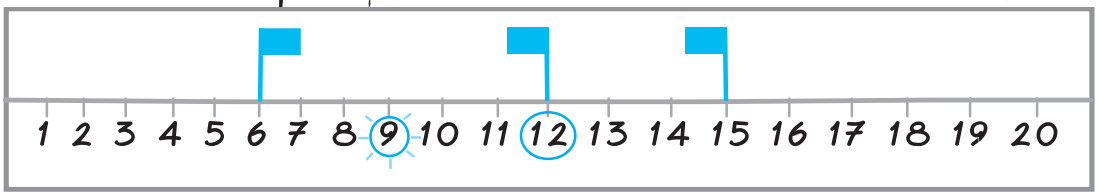

Razia makes a guess.

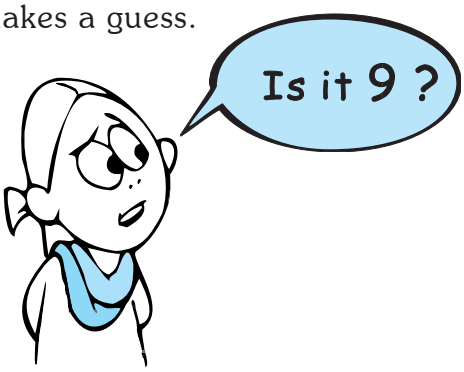

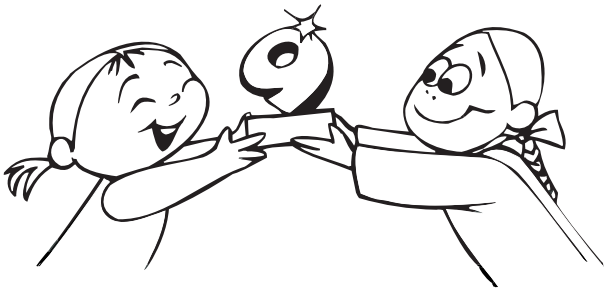

GAME FOR TWO

1. Draw a different number line in your notebook, for example, from 21 to 40. Play the game on this number line.

   Try to guess the number in less than 5 chances.

2. Guess the number written on the folded paper from the clues.

   Clues: ? > 43 ? < 54 ? < 50 ? < 45