Squirrel jump

The squirrel starts from zero and jumps two numbers at a time.

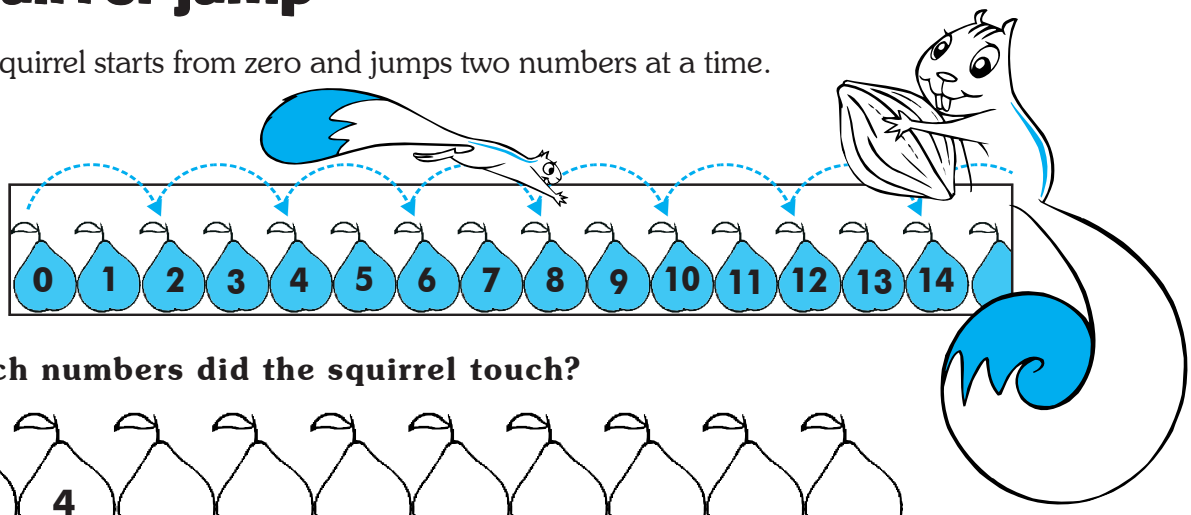

Which numbers did the squirrel touch?

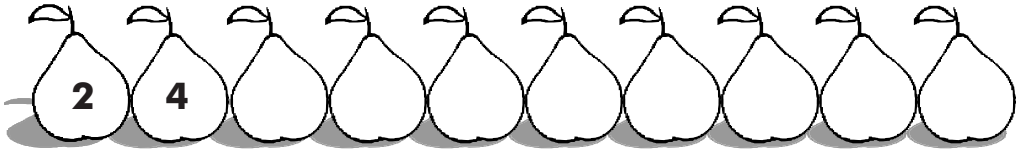

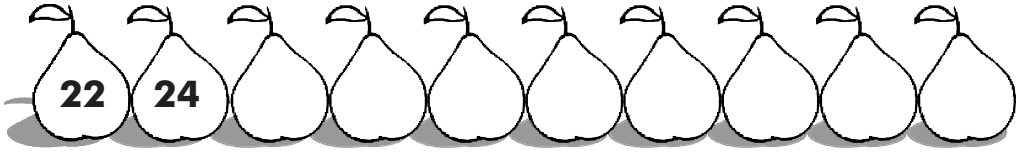

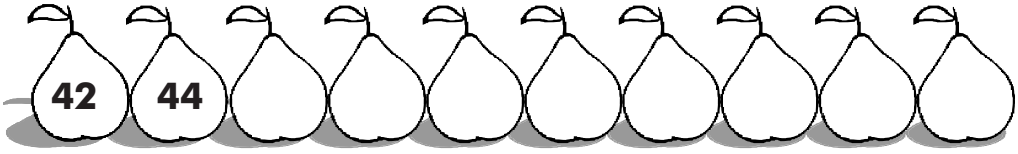

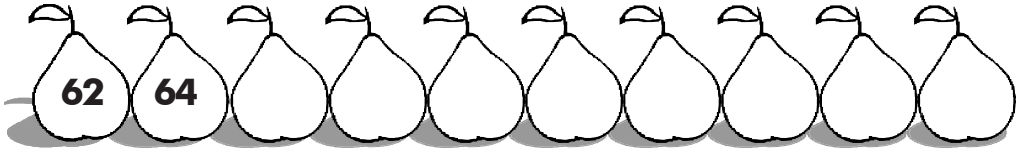

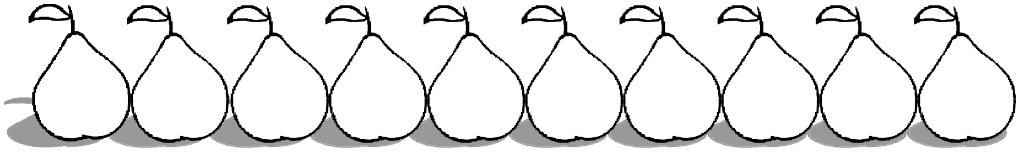

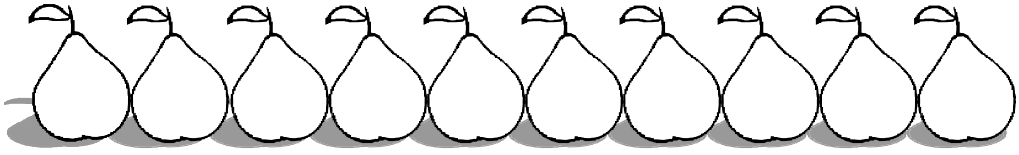

EXERCISE

Write down ten numbers after 190 that the squirrel touched.

Circle the numbers that the squirrel touched:

23, 27, 28, 88, 96, 121.

Now the squirrel starts jumping from one.

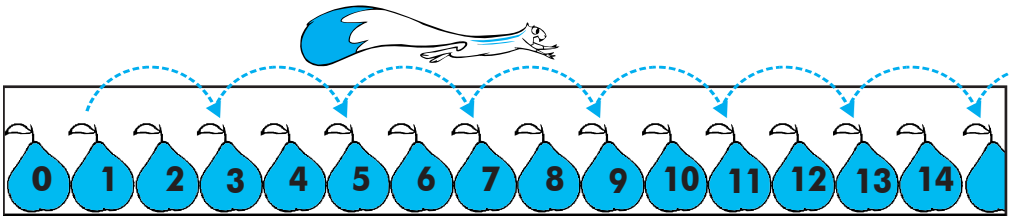

Which numbers did the squirrel touch?

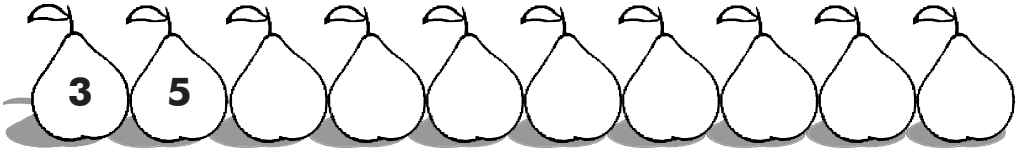

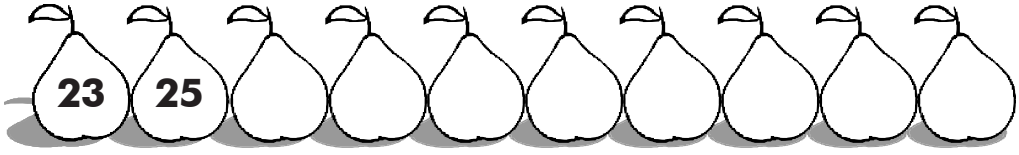

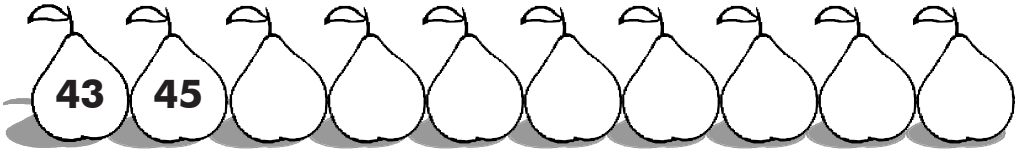

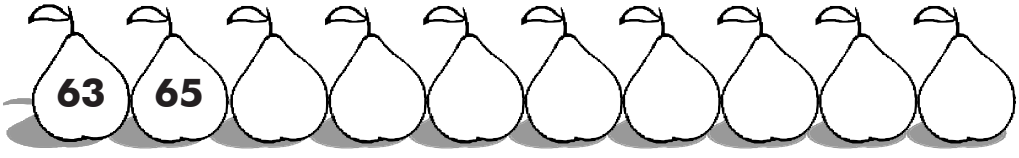

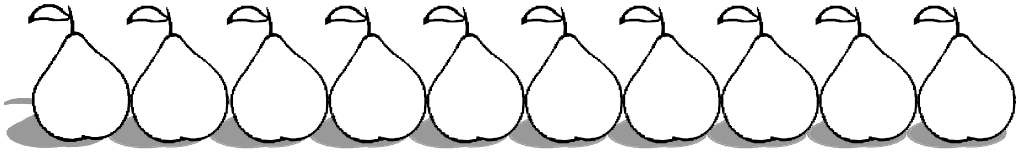

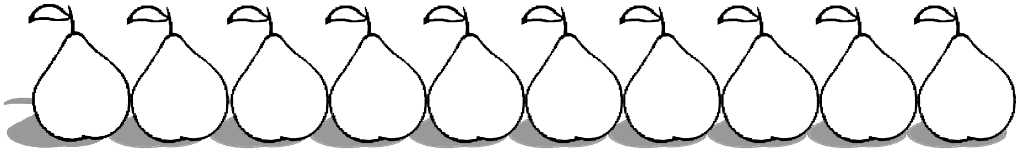

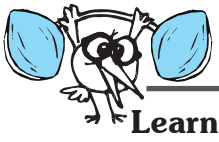

EXERCISE

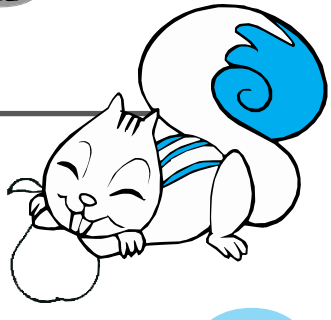

Learn these different ways of counting:

Count up and count down starting from any number.

Count in jumps of 2, 3, 5 and10.